Mathematics 1

MELC:

Lesson 4: Counting numbers up to 50

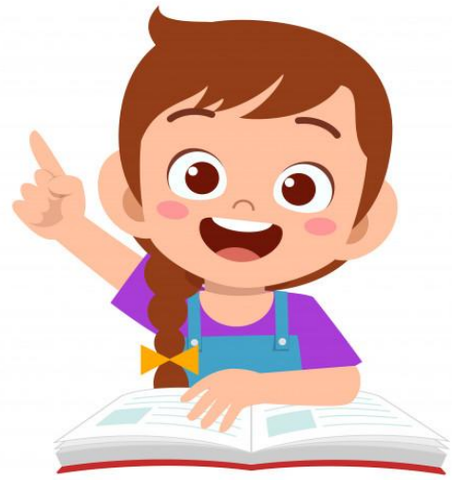

What I need to know

Today, you will learn to read and write numbers up to 50 in symbols and in words. You will also learn to count number of objects by ones and tens.

What I know

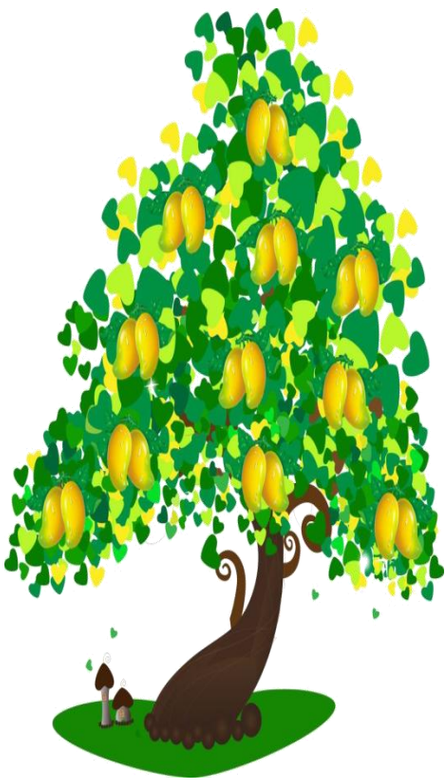

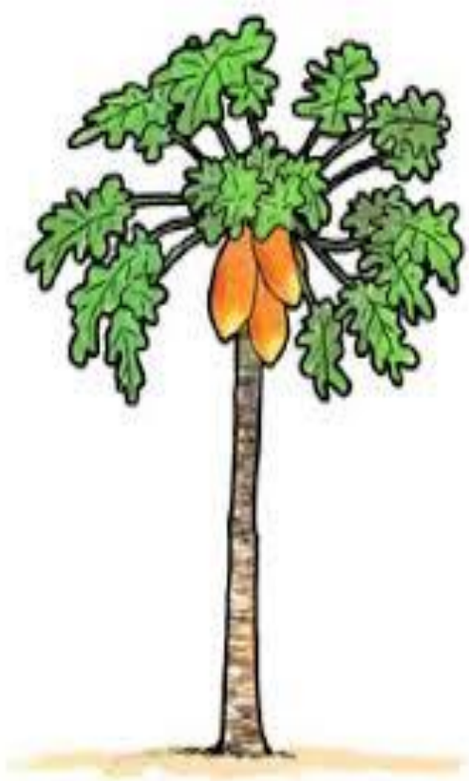

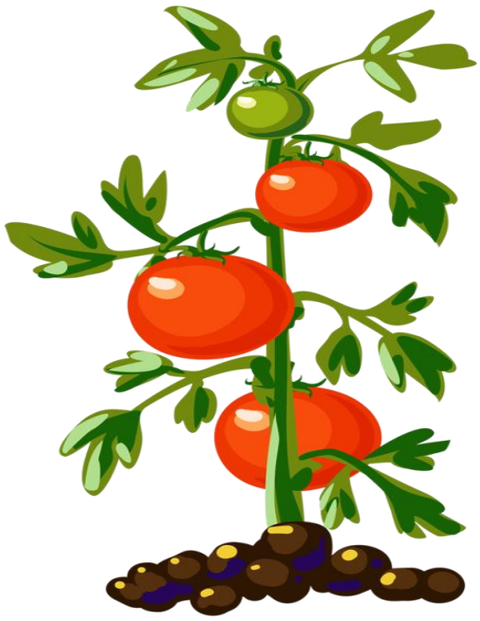

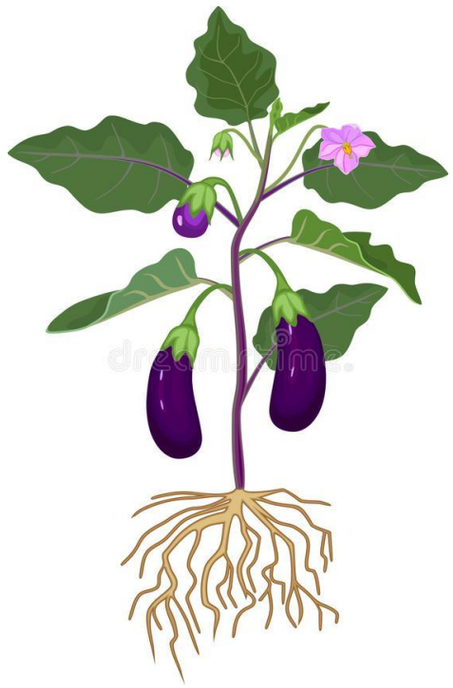

Can you name the fruits and vegetables in the pictures?

How many fruits can you see in each plant?

_____mangoes _____eggplants

_____papayas _____tomatoes

What I know.

Write the number of objects in each set.

1. 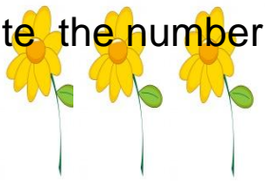

_____

2. 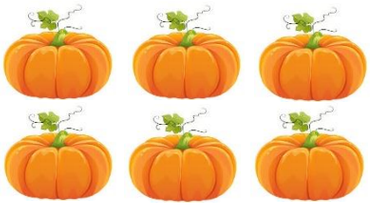

_____

3. 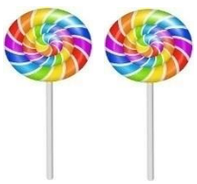

_____

4. 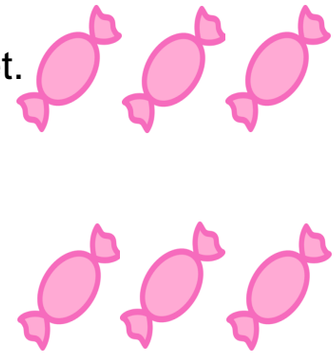

_____

5. 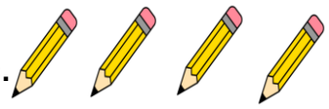

_____

What's new?

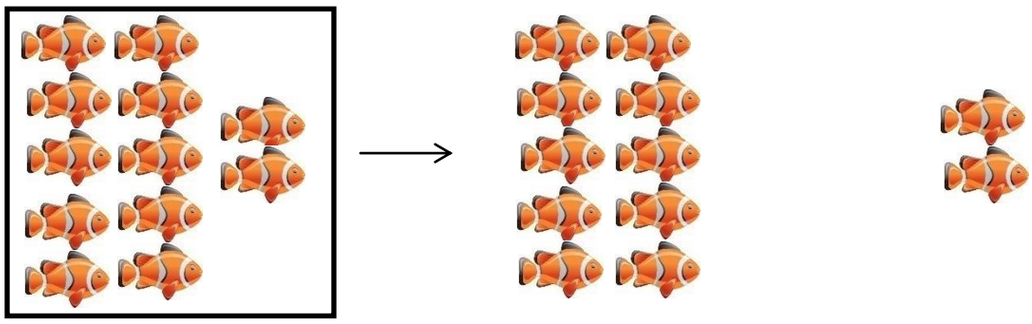

Grouping things by 10s helps make counting easy.

12 → 10 and 2

_____tens and _____ones

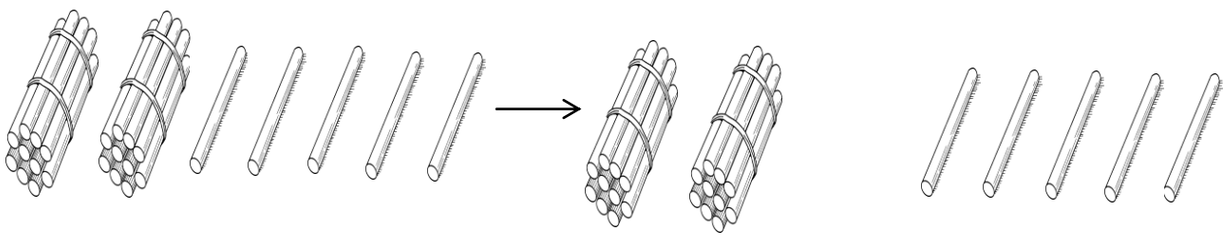

25 → 10 and 10 and 5

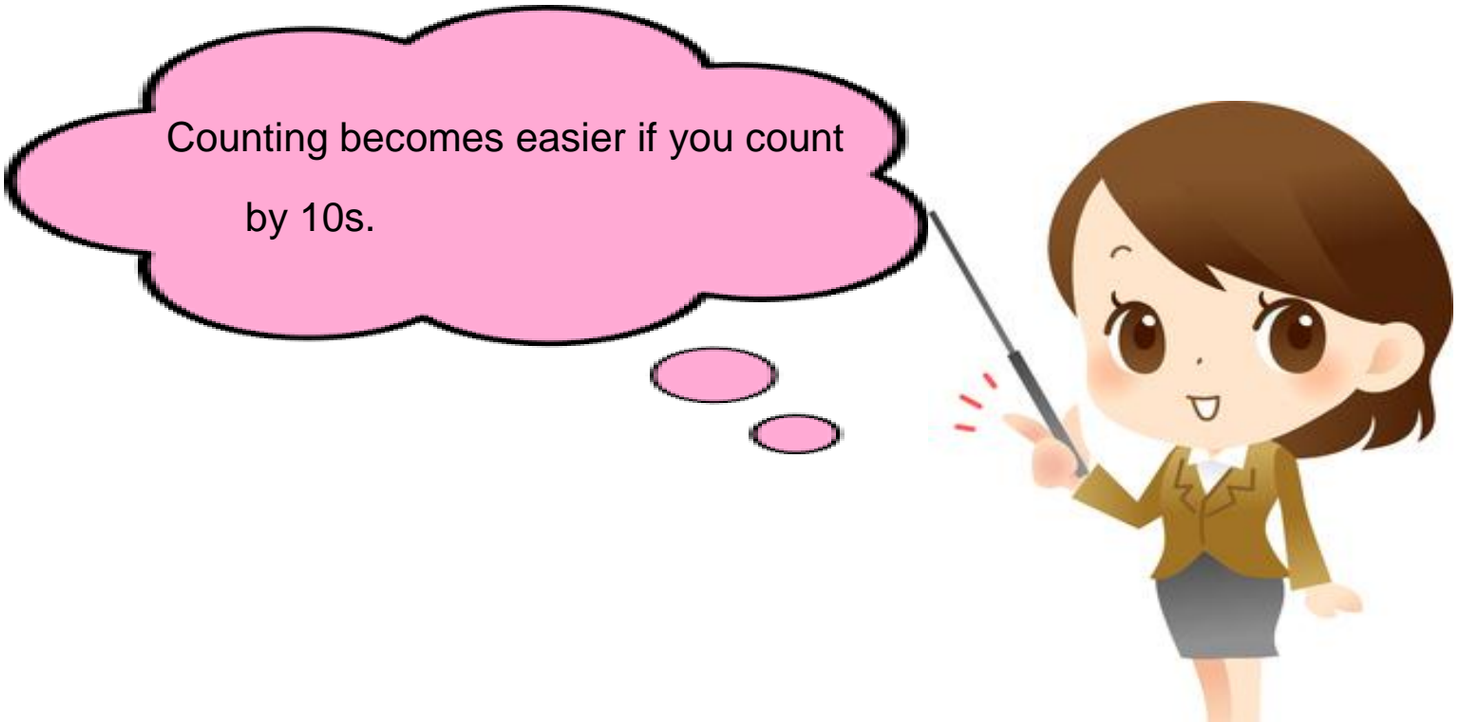

These are the number words for 11 to 19

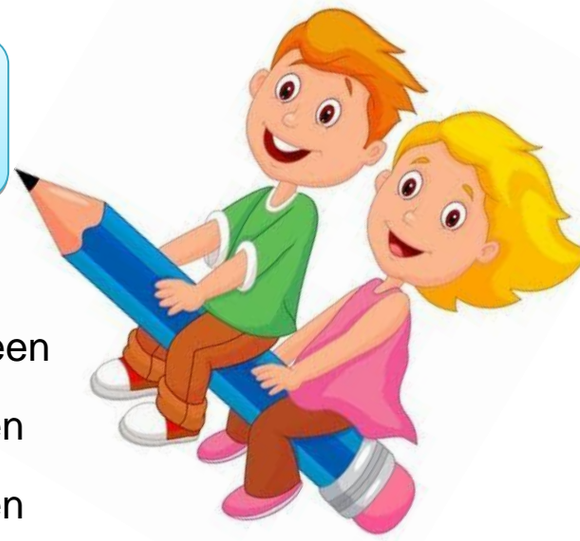

11 ⟶ eleven

12 ⟶ twelve

13 ⟶ thirteen

14 ⟶ fourteen

15 ⟶ fifteen

16 ⟶ sixteen

17 ⟶ seventeen

18 ⟶ eighteen

19 ⟶ nineteen

What is it?

Try grouping these objects by 10s

38 ⟶

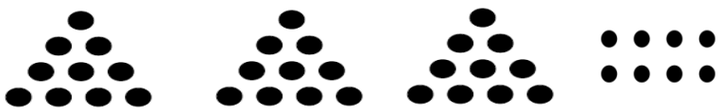

How many tens are there? _____

How many ones? _____

48 ⟶

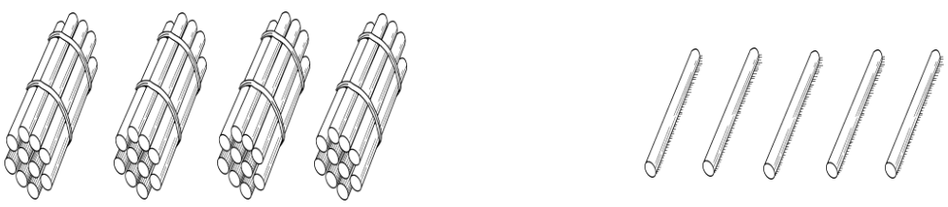

How many tens are there? _____

How many ones? _____

What is it?

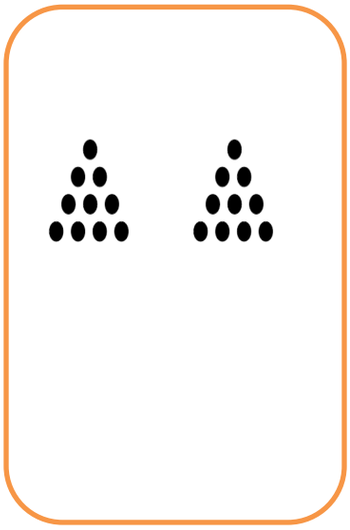

A. For numerals 20 to 90, Count by 10s.

20 - twenty

_____ tens

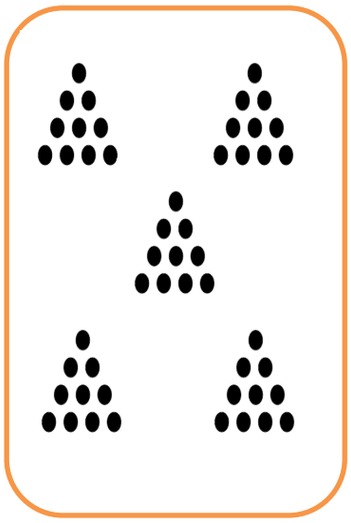

50 - fifty

_____ tens

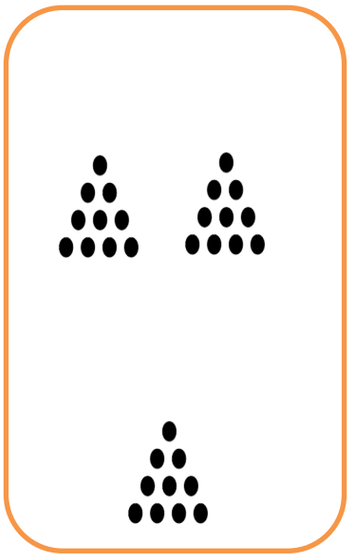

30 - tens

_____ tens

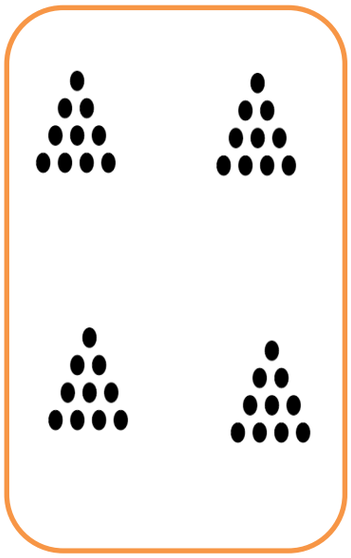

40 - forty

_____ tens

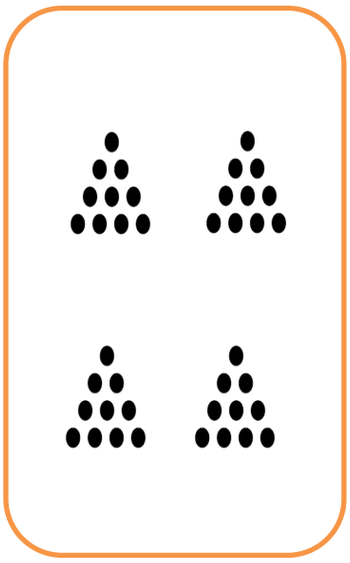

40 - forty

_____ tens

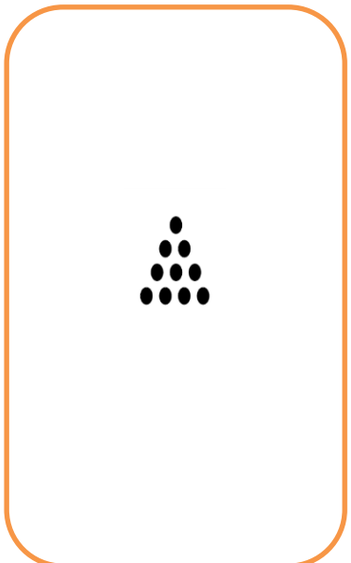

10-ten

_____ tens

B. Fill in the missing numbers. Count by 10s.

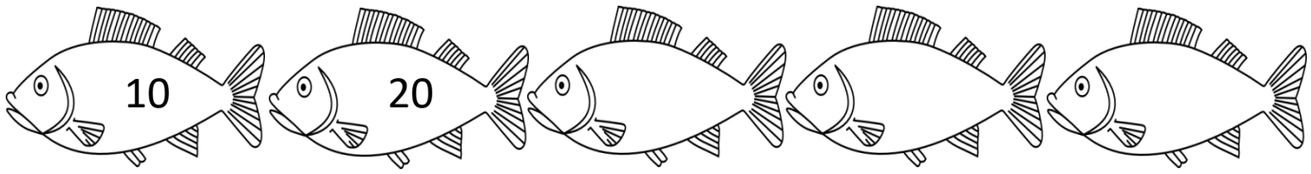

C. Count how many tens and ones. Write the number in the box.

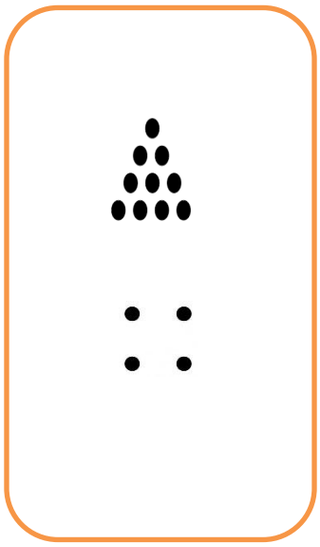

1. ☐

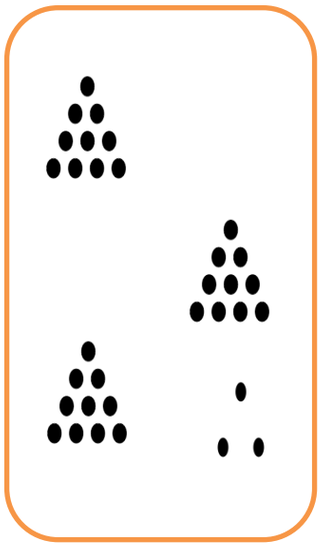

2. ☐

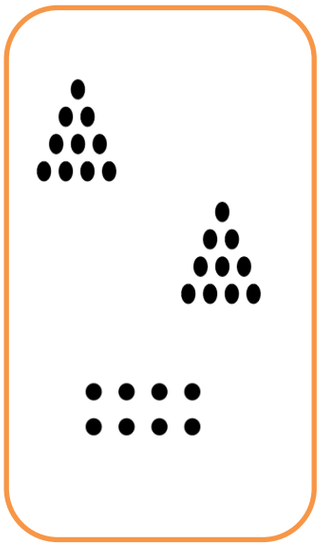

3. ☐

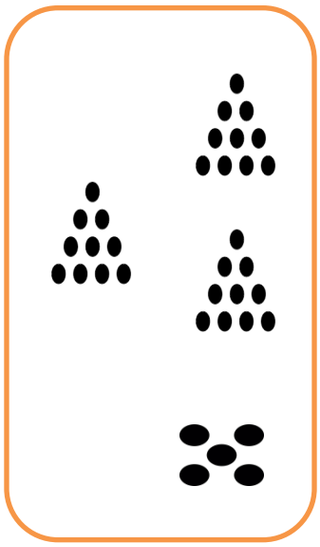

☐

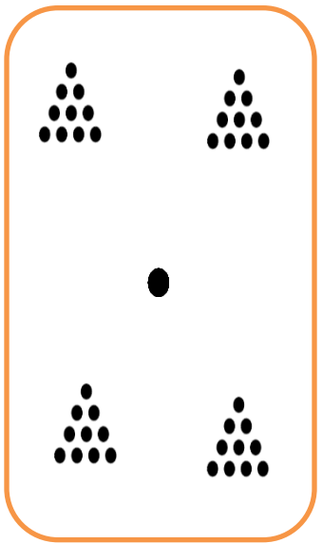

☐

4. 5.

D. Circle the correct number in the box. Each 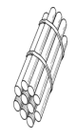 is equal to 10.

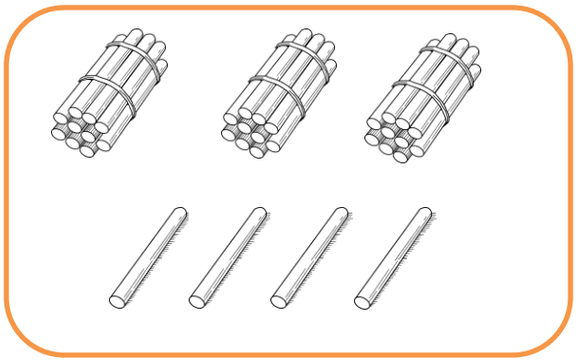

1.

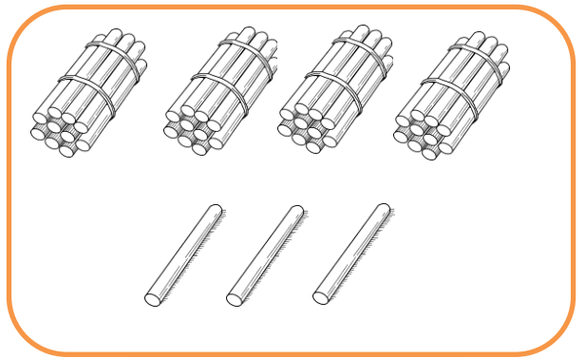

43 34 14

2.

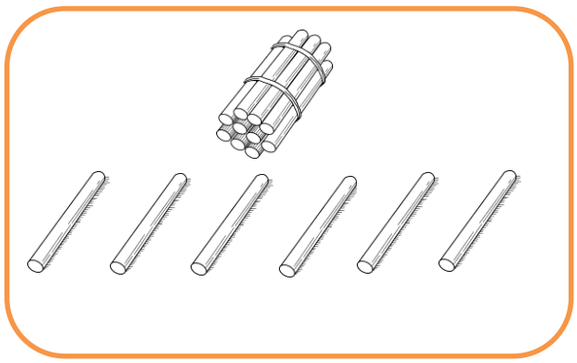

23 43 13

3.

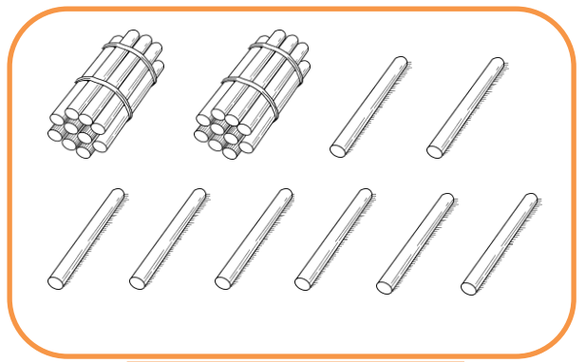

6 16 31

4.

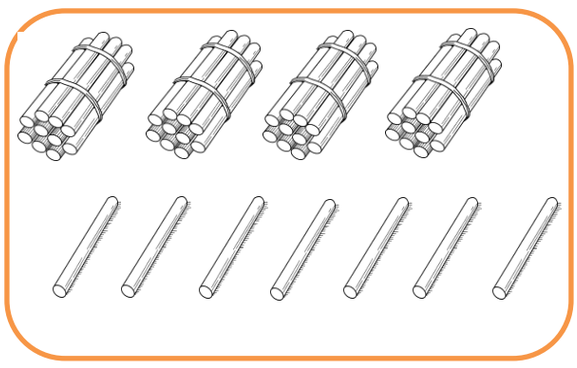

38 18 28

5. 17 47 27

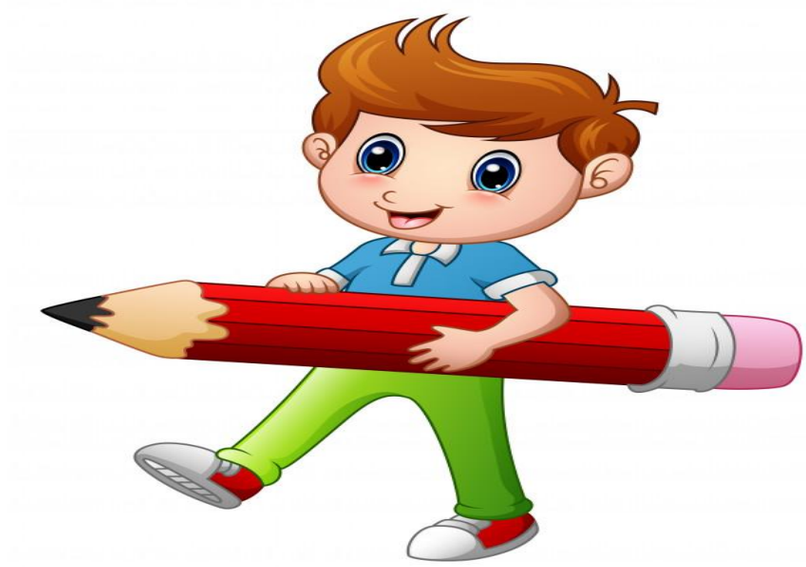

D. Write the numeral.

1. eighteen _____
2. nineteen _____
3. forty-four _____
4. eleven _____
5. twelve _____

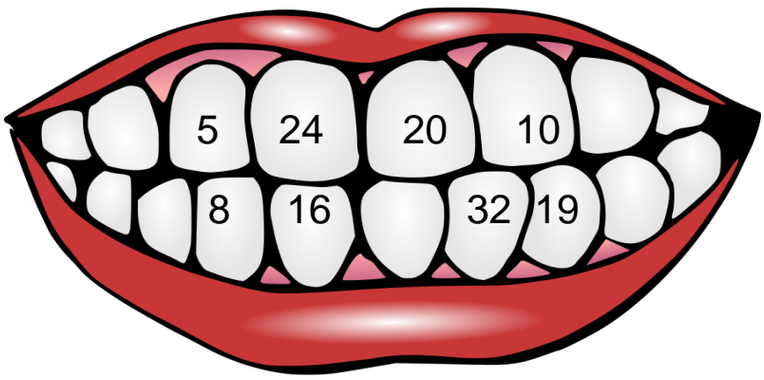

E. How many teeth does an adult person have? Look for the largest number below. Write it inside the box.

What I have learned.

We learned to read and write numbers

Up to 50 in symbols and in words.

What I can do.

Write the missing numbers.

1			4		6	7	8		10
	12	13		15		17		19	20
21		23	24		26		28		
31	32		34			37		39	40
		43			46		48		50

Assessment

With the help of your guardian,encircle the correct number word for each set of objects.

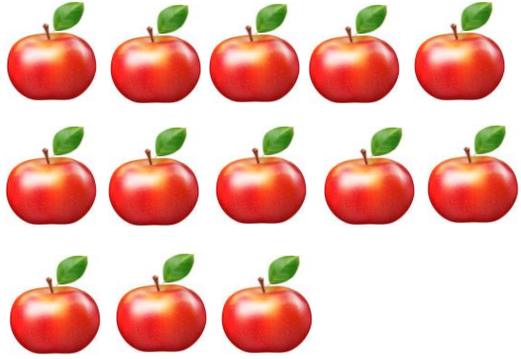

thirteen fourteen fifteen

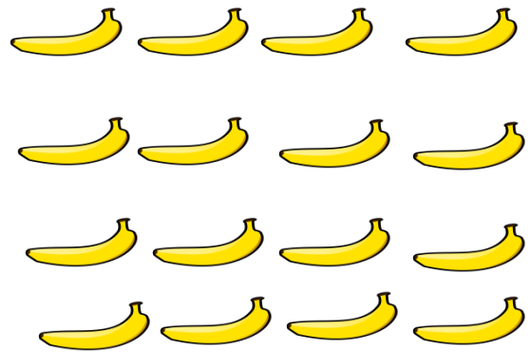

fifteen sixteen seventeen

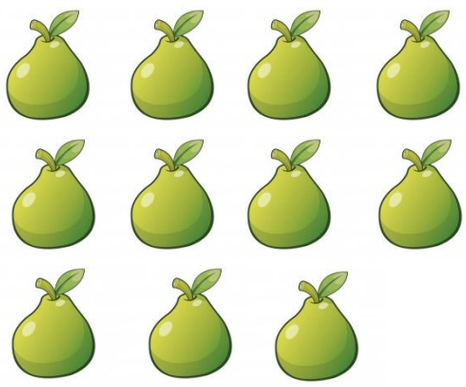

eleven twelve thirteen

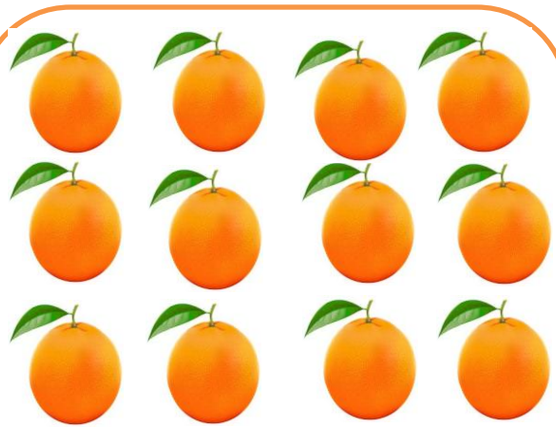

twelve thirteen fourteen